ARVU 16 KÜMNENDKOOSTIS

205.

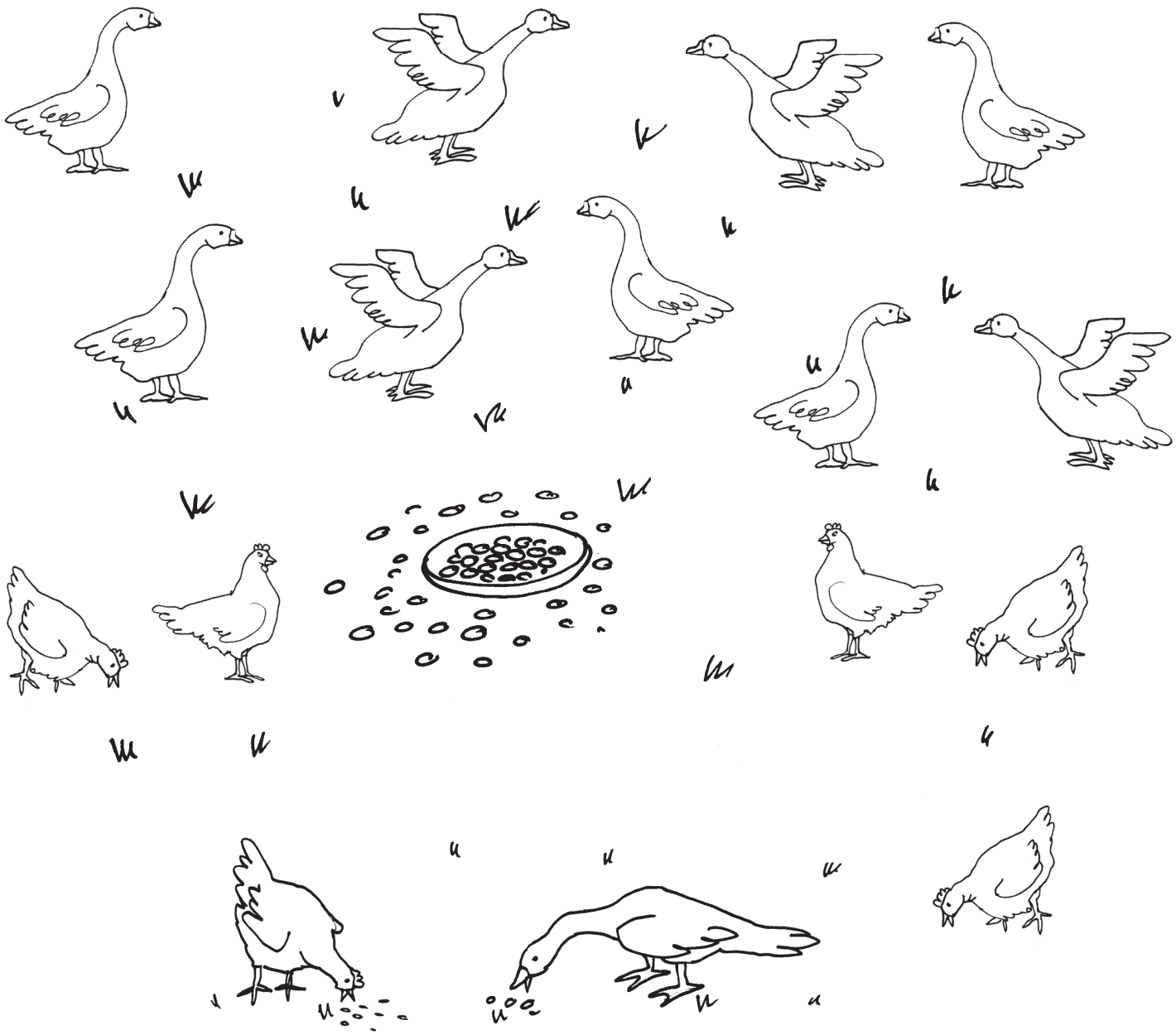

Vasta küsimustele. Täida lüngad.

Mitu lindu on pildil? .....

Mitu hane on pildil? .....

Mitu kana on pildil? .....

16 on ..... ja ..... .

10 ja ..... on 16.

206.

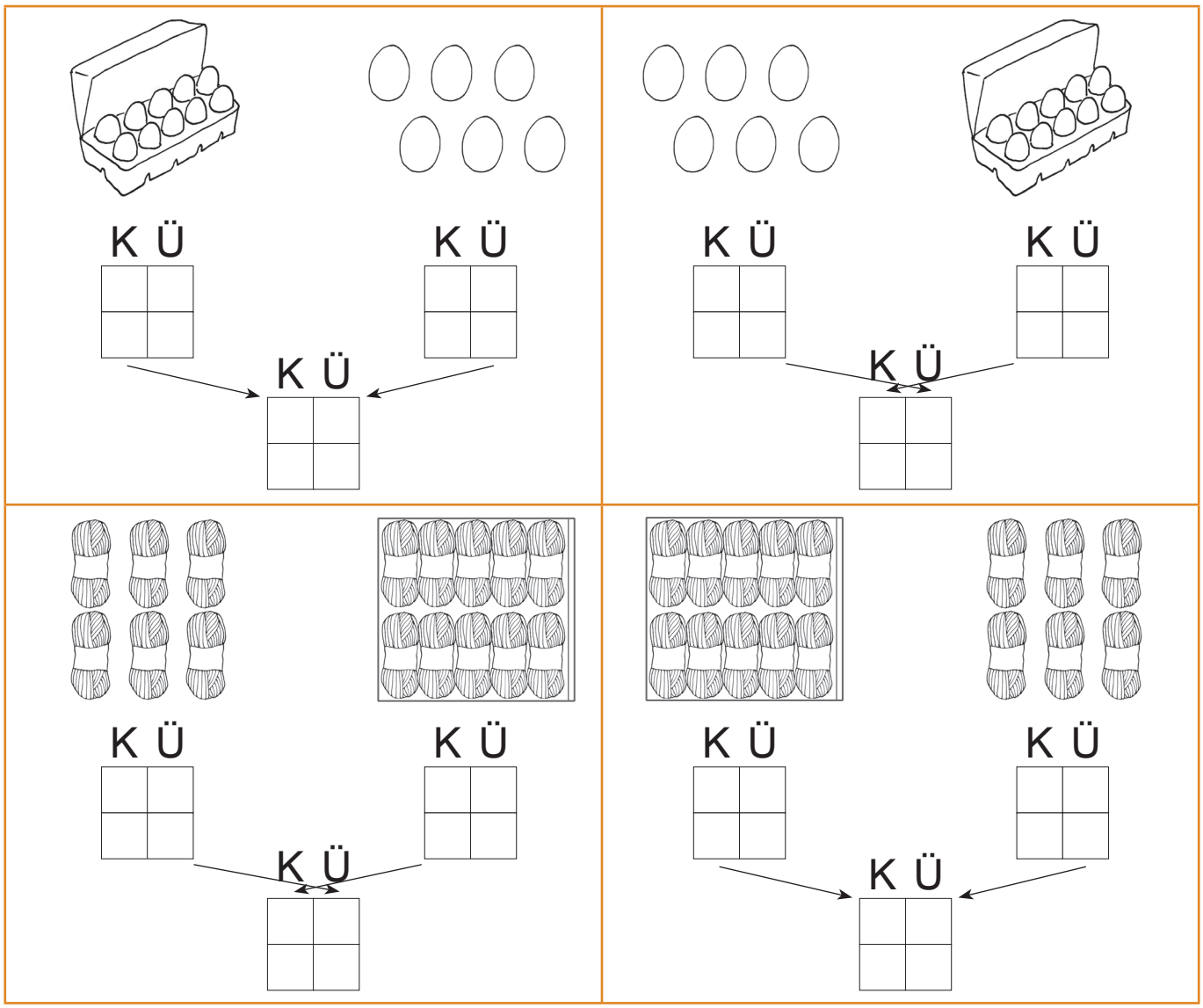

Kirjuta pildi järgi arvud.

207.

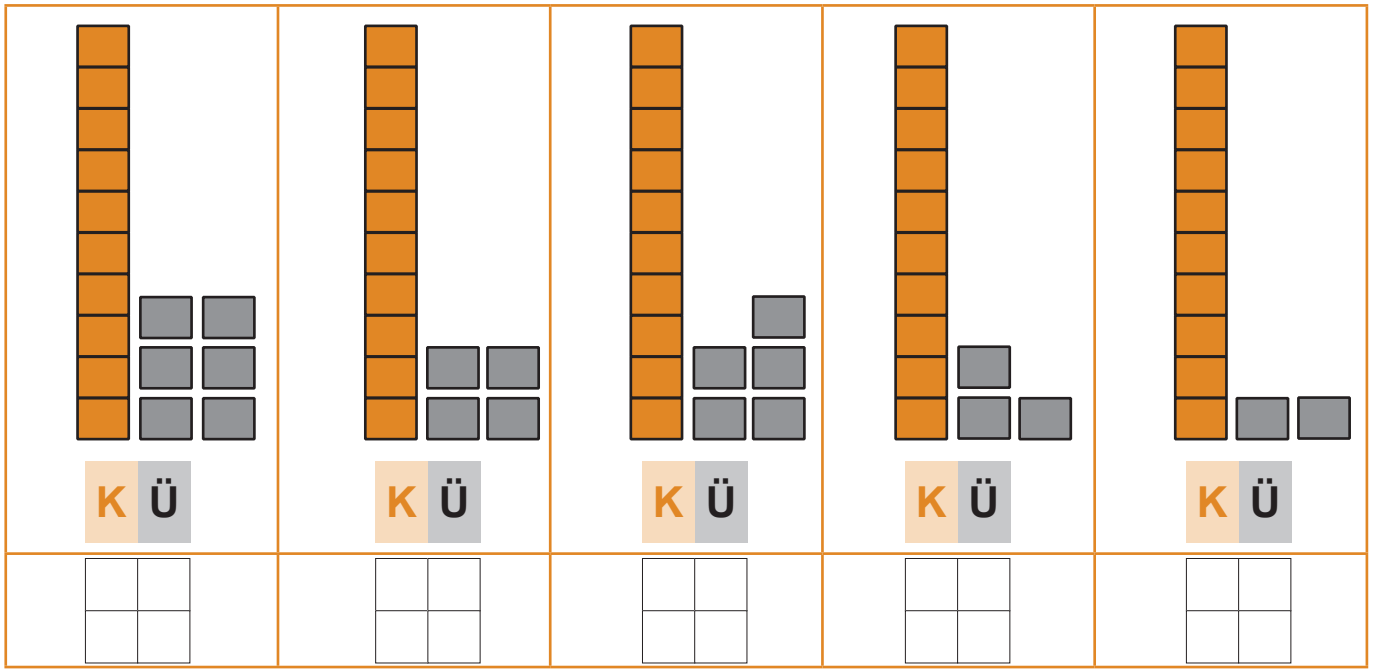

Mis arv on pildil? Kirjuta arvu kümneline ja ühelised.

208. Värvi nõutud arv. Täida lüngad.

14 ..... K ..... Ü	12 ..... K ..... Ü	16 ..... K ..... Ü
11 ..... K ..... Ü	15 ..... K ..... Ü	13 ..... K ..... Ü

209.

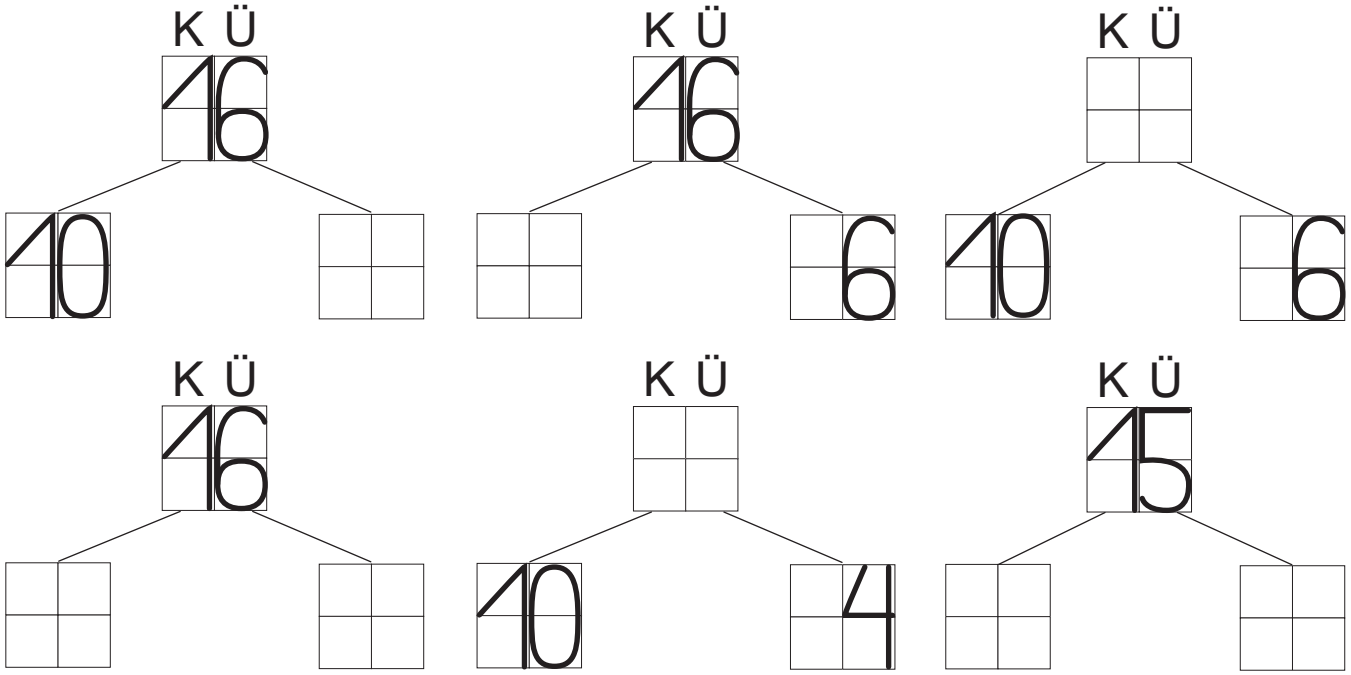

Kirjuta arvu asendajad. Räägi.

210. Kirjuta arvu kümneline ja ühelised.

	K		Ü
12 on		ja	
10 on		ja	
16 on		ja	
9 on		ja	
13 on		ja	
15 on		ja	

211. Nimeta ja kirjuta saadud arvud.

1 kümneline ja **5** ühelist	**1** kümneline ja **2** ühelist
0 kümnelist ja **4** ühelist	**1** kümneline ja **6** ühelist
1 kümneline ja **3** ühelist	**1** kümneline ja **1** üheline

212. Piira joonega kuus-teist eurot.

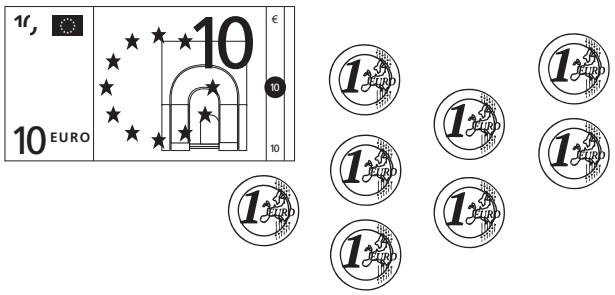

Üle jäi ..... eurot.

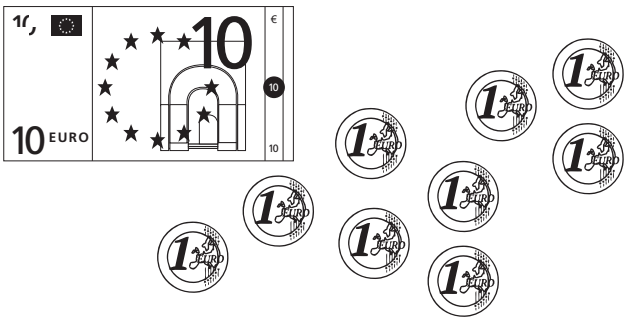

Üle jäi ..... eurot.